Numbers to 50

1

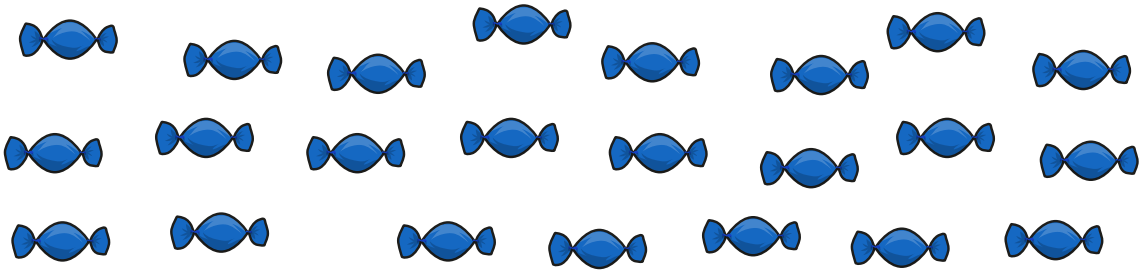

a) How many sweets are there?

There are 23 sweets.

b)

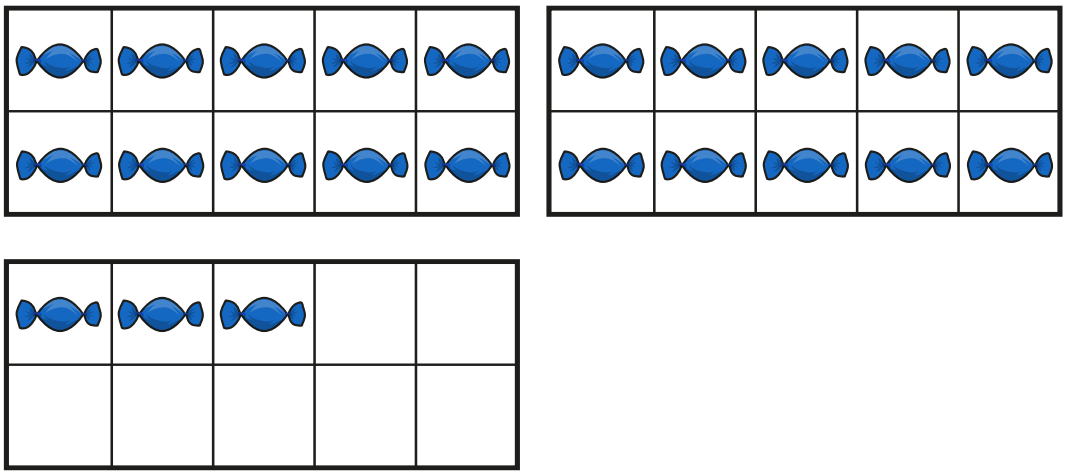

How many sweets are there?

There are 23 sweets.

c) Which were easier to count? Why?

2

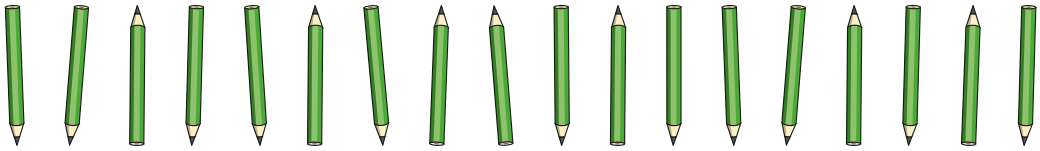

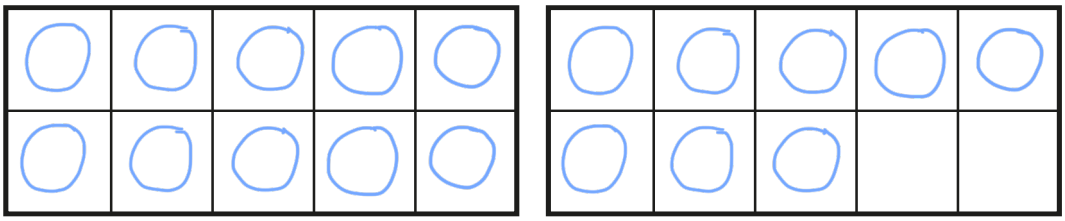

a) Draw counters to show how many pencils there are.

b) Complete the sentence.

There are 18 pencils.

c) How do you know you have counted them all?

3

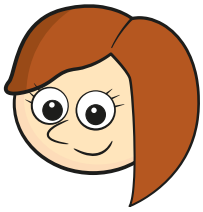

I am going to count from 21 to 36

Will Rosie say the number 29? Yes

How do you know?

© White Rose Maths 2019